



MEASURING VOLUME

Read the Volume


Look at the cups below. Each one is holding a different volume.
Write the volume measurement on the line below.




1) _____




2) _____




3) _____



4) _____



5) _____



6) _____

